UK Seas and Rivers

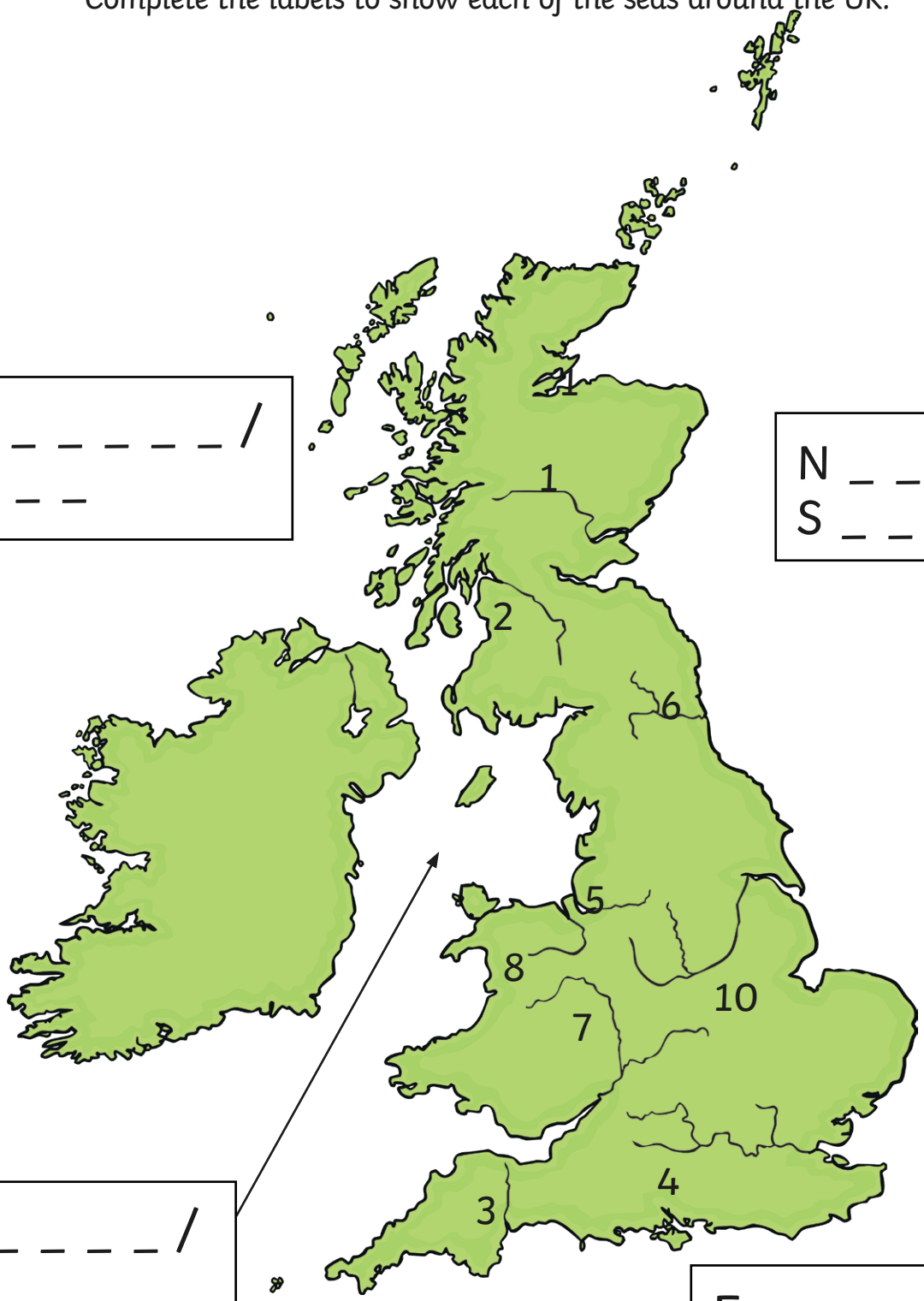

Complete the labels to show each of the seas around the UK.

A _ _ _ _ _ _ _ _ /
O _ _ _ _

N _ _ _ _ /
S _ _

I _ _ _ _ /
S _ _

E _ _ _ _ _ _ /
C _ _ _ _ _ _

UK Seas and Rivers

Fill in the table below to show where each of these rivers are in the UK.

Number on map	Name of river
	Thames
	Severn
	Trent
	Tay
	Bann
	Tyne
	Clyde
	Dee
	Mersey
	Exe

UK Seas and Rivers

Fill in the table below to show where each of these rivers are in the UK.

Number on map	Name of river
	Thames
	Severn
	Trent
	Tay
	Bann
	Tyne
	Clyde
	Dee
	Mersey
	Exe

twinkl planit visit twinkl.com
Geography | Year3 | | Rivers and Seas | Lesson 2

UK Seas and Rivers

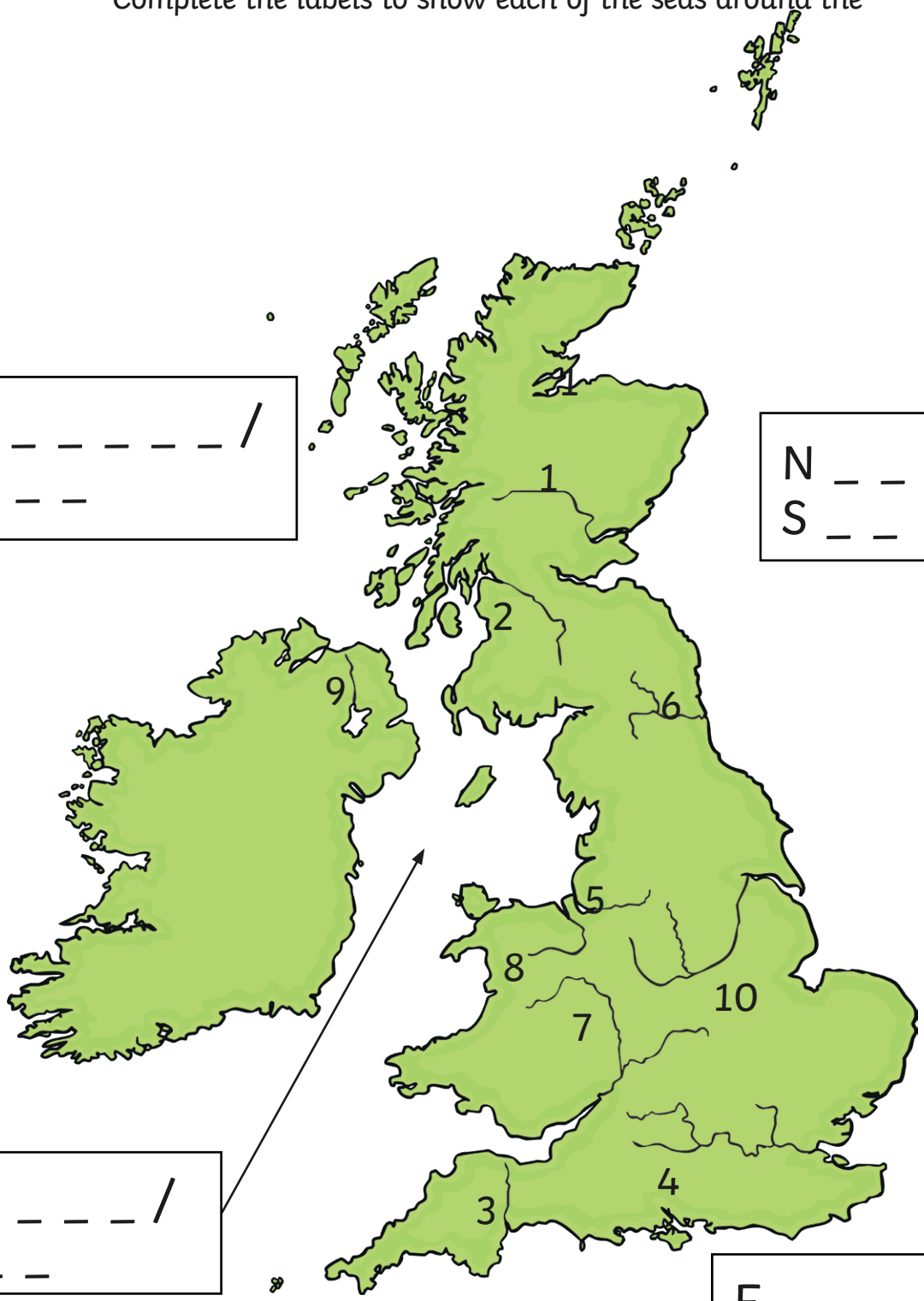

Complete the labels to show each of the seas around the

A _ _ _ _ _ _ _ _ /
O _ _ _ _

N _ _ _ _ /
S _ _

I _ _ _ _ /
S _ _

E _ _ _ _ _ /
C _ _ _ _ _ _

UK Seas and Rivers

Fill in the table below to show where each of these rivers are in the UK, and the sea that each one flows into.

Number on map	Name of river	Sea it flows into
	Thames	
	Severn	
	Trent	
	Tay	
	Bann	
	Tyne	
	Clyde	
	Dee	
	Mersey	
	Exe	

UK Seas and Rivers

Fill in the table below to show where each of these rivers are in the UK, and the sea that each one flows into.

Number on map	Name of river	Sea it flows into
	Thames	
	Severn	
	Trent	
	Tay	
	Bann	
	Tyne	
	Clyde	
	Dee	
	Mersey	
	Exe	

twinkl planit visit twinkl.com
Geography | Year3 | | Rivers and Seas | Lesson 2

UK Seas and Rivers

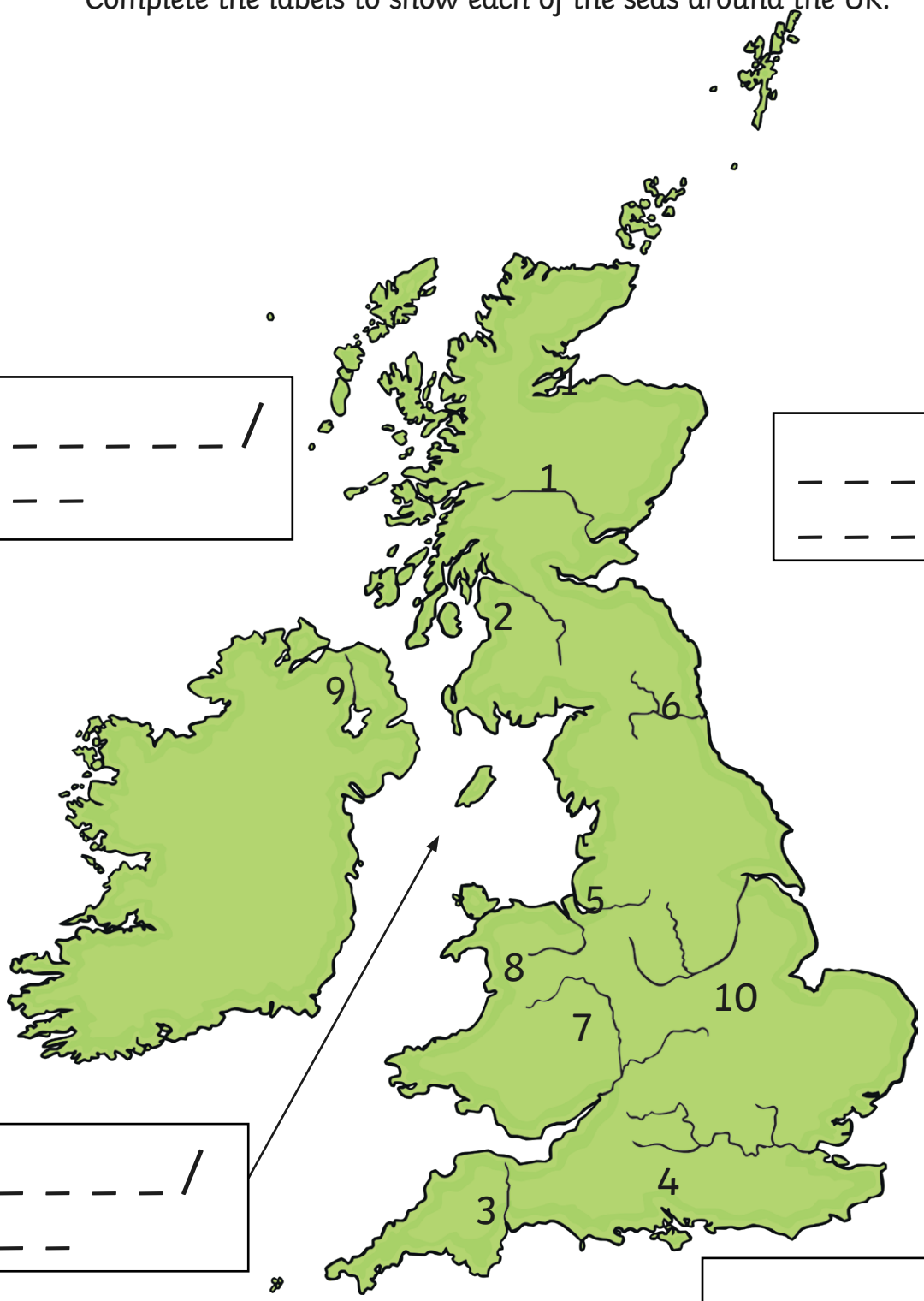

Complete the labels to show each of the seas around the UK.

_ _ _ _ _ _ _ _ _ /
_ _ _ _ _

_ _ _ _ _ /
_ _ _

_ _ _ _ _ /
_ _ _

_ _ _ _ _ _ _ /
_ _ _ _ _ _ _

UK Seas and Rivers

Fill in the table with the names of the rivers in the UK, and the sea that each one flows into.

Number on map	Name of river	Sea it flows into
1		
2		
3		
4		
5		
6		
7		
8		
9		
10		

UK Seas and Rivers

Fill in the table with the names of the rivers in the UK, and the sea that each one flows into.

Number on map	Name of river	Sea it flows into
1		
2		
3		
4		
5		
6		
7		
8		
9		
10		

twinkl planit visit twinkl.com
Geography | Year3 | | Rivers and Seas | Lesson 2

UK Seas and Rivers Answers

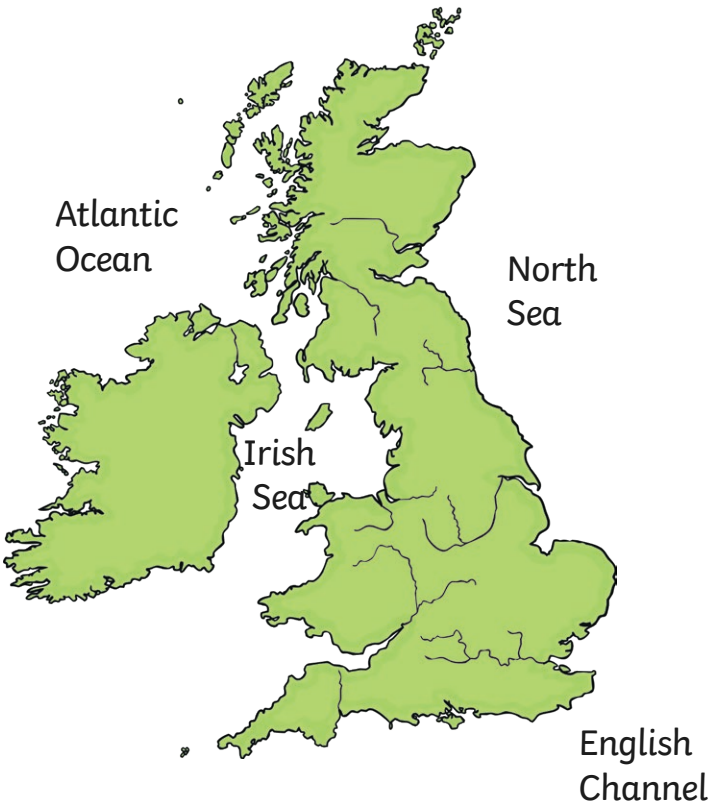

Number on map	Name of river ★
4	Thames
7	Severn
10	Trent
1	Tay
9	Bann
6	Tyne
2	Clyde
8	Dee
5	Mersey
3	Exe

Number on map	Name of river	Sea it flows into ★★
4	Thames	**North Sea**
7	Severn	**Atlantic Ocean**
10	Trent	**North Sea**
1	Tay	**North Sea**
9	Bann	**Atlantic Ocean**
6	Tyne	**North Sea**
2	Clyde	**Atlantic Ocean**
8	Dee	**Irish Sea**
5	Mersey	**Irish Sea**
3	Exe	**English Channel**

Number on map	Name of river	Sea it flows into ★★★
1	**Tay**	**North Sea**
2	**Clyde**	**Atlantic Ocean**
3	**Exe**	**English Channel**
4	**Thames**	**North Sea**
5	**Mersey**	**Irish Sea**
6	**Tyne**	**North Sea**
7	**Severn**	**Atlantic Ocean**
8	**Dee**	**Irish Sea**
9	**Bann**	**Atlantic Ocean**
10	**Trent**	**North Sea**