Find 1/4 of a number

A) 1/4 of 8 is =_____

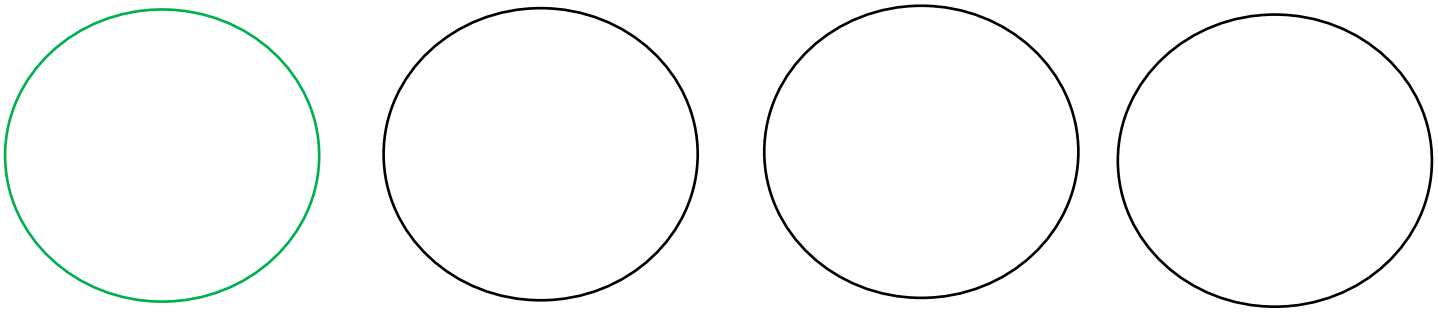

B) 1/4 of 12 is =_____

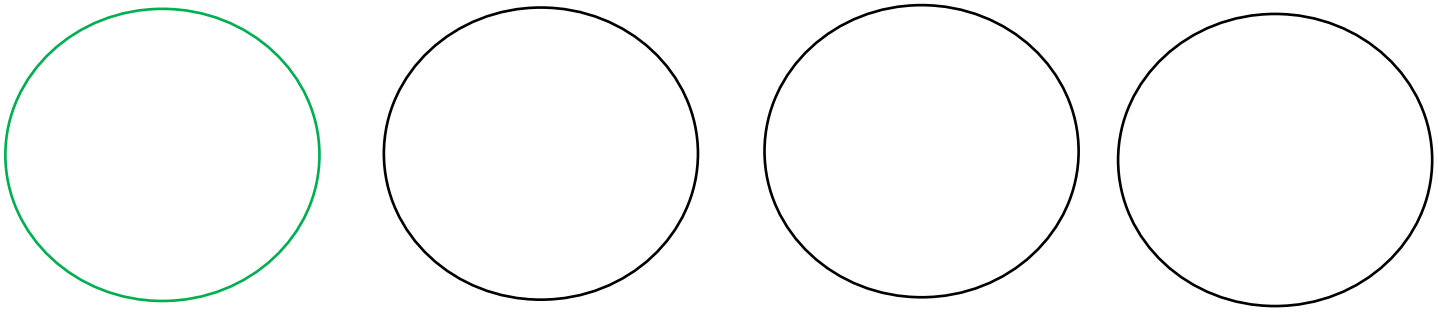

C) 1/4 of 16 is =_____

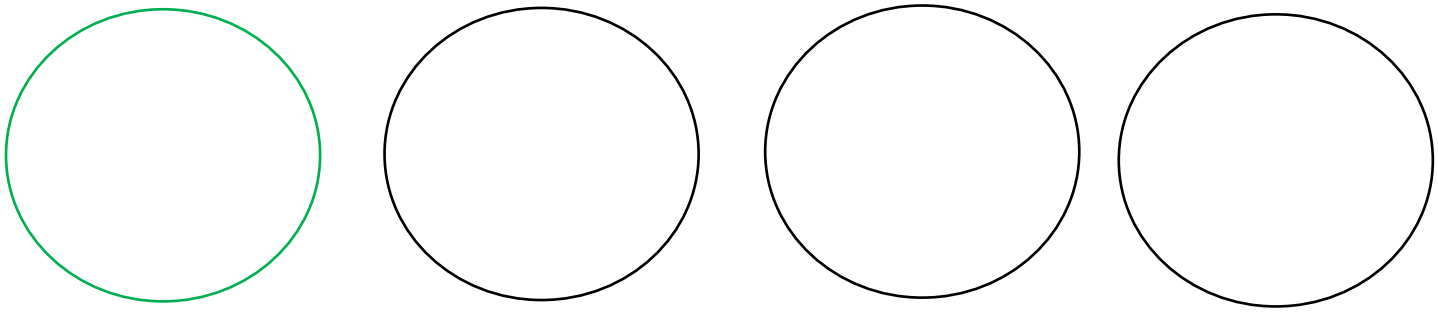

D) 1/4 of 4 is =_____

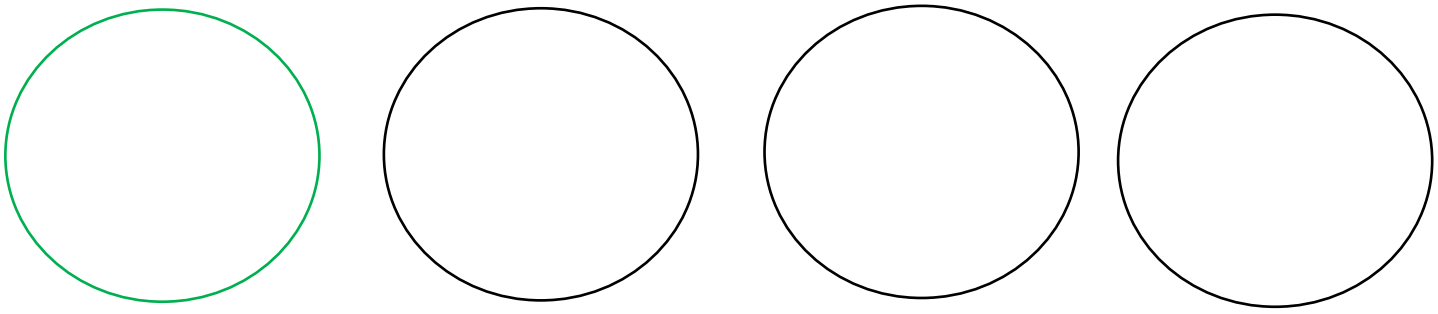