# One Quarter

One quarter can be written $\frac{1}{4}$ or $\frac{2}{8}$ or $\frac{3}{12}$

One quarter of each of these figures is shaded:

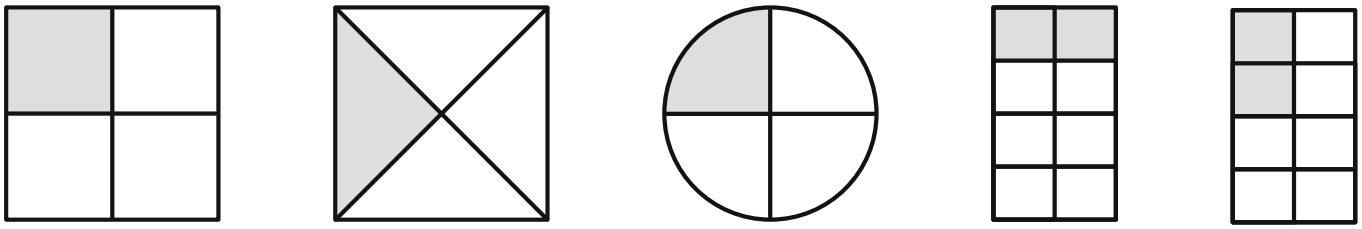

**Colour one quarter of each of these shapes:**

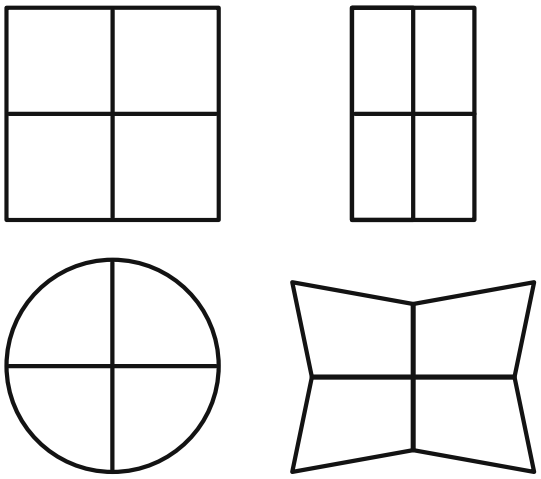

What number is a quarter of 4? _____

What number is a quarter of 8? _____

What number is a quarter of 12? _____

What number is a quarter of 16? _____

What number is a quarter of 20? _____

What number is a quarter of 40? _____

**Colour one quarter of each of these groups of animals:**

**a.**

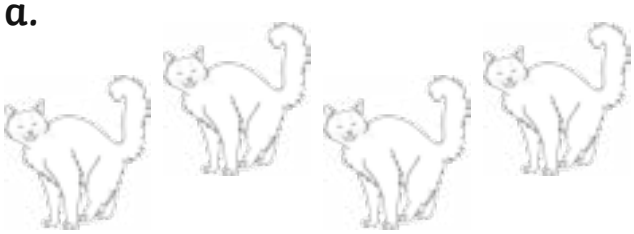

**b.**

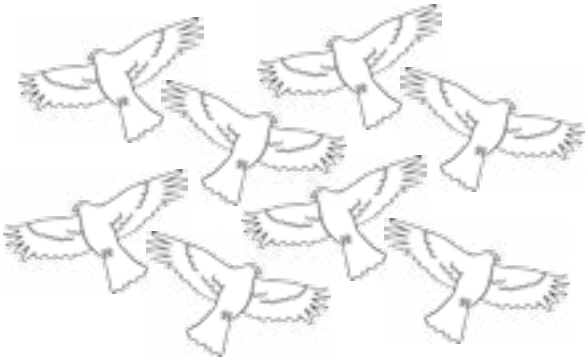

**c.**

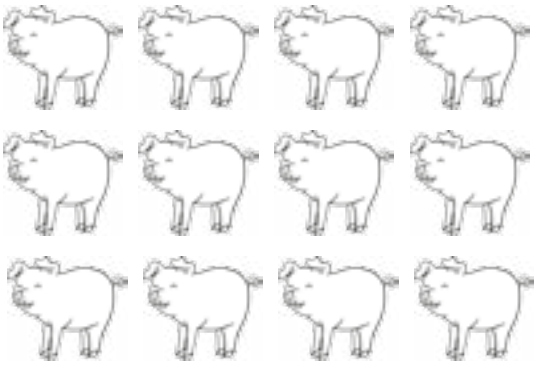

# One Quarter **Answers**

One quarter can be written $\frac{1}{4}$ or $\frac{2}{8}$ or $\frac{3}{12}$

One quarter of each of these figures is shaded:

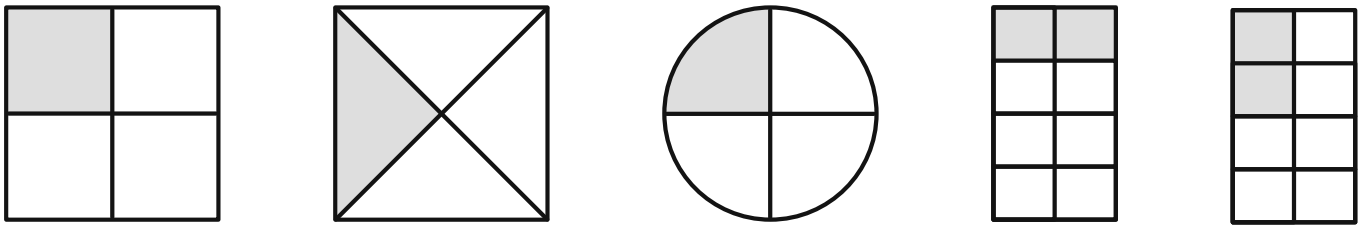

**Colour one quarter of each of these shapes:**

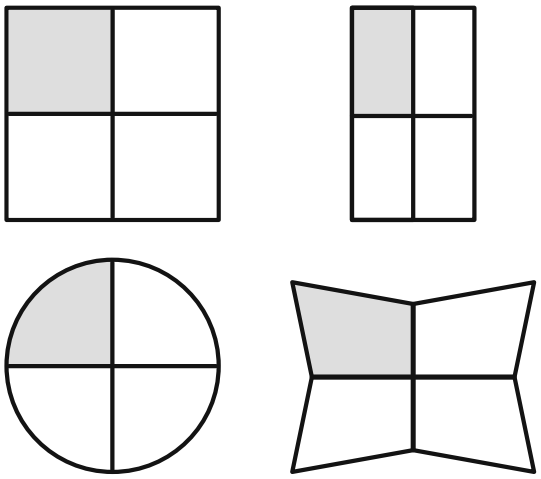

| | |
|---|---|
| What number is a quarter of 4? | **1** |
| What number is a quarter of 8? | **2** |
| What number is a quarter of 12? | **3** |
| What number is a quarter of 16? | **4** |
| What number is a quarter of 20? | **5** |
| What number is a quarter of 40? | **10** |

**Colour one quarter of each of these groups of animals:**

**a.**

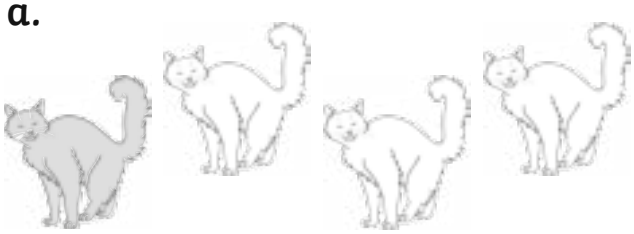

**b.**

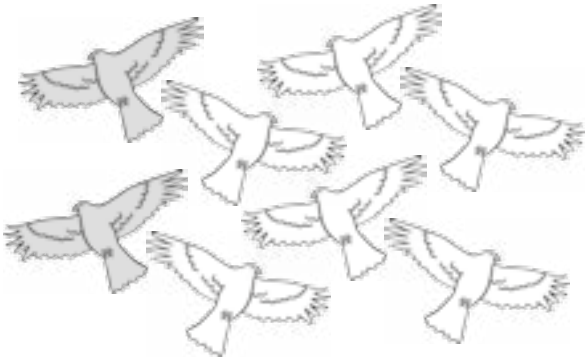

**c.**

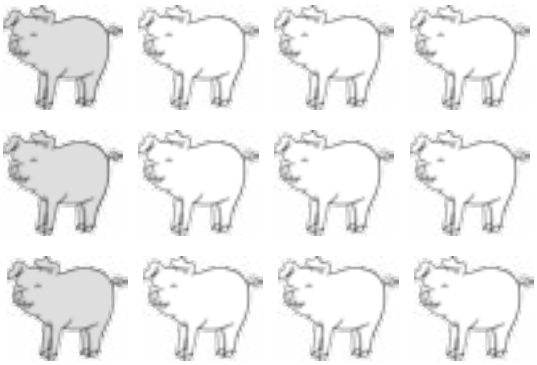