Find a 1/3 of each number

A) 1/3 of 6 is =_____

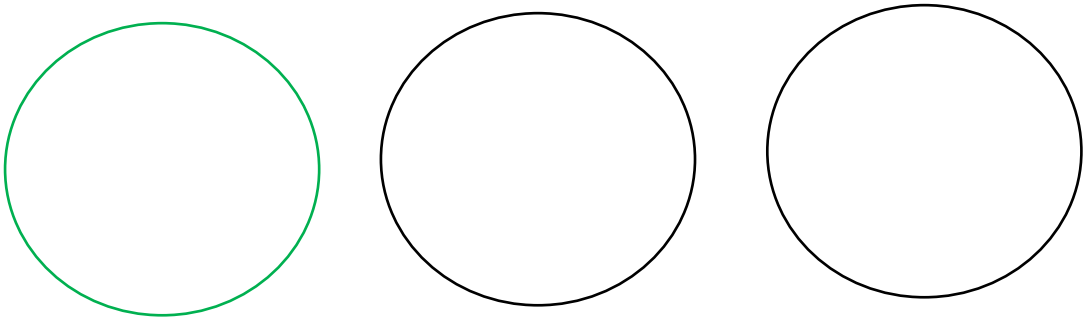

B) 1/3 of 9 is =_____

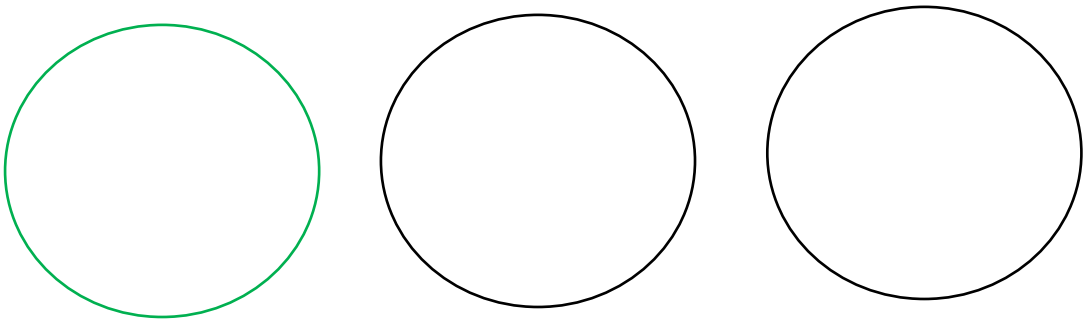

C) 1/3 of 15 is =_____

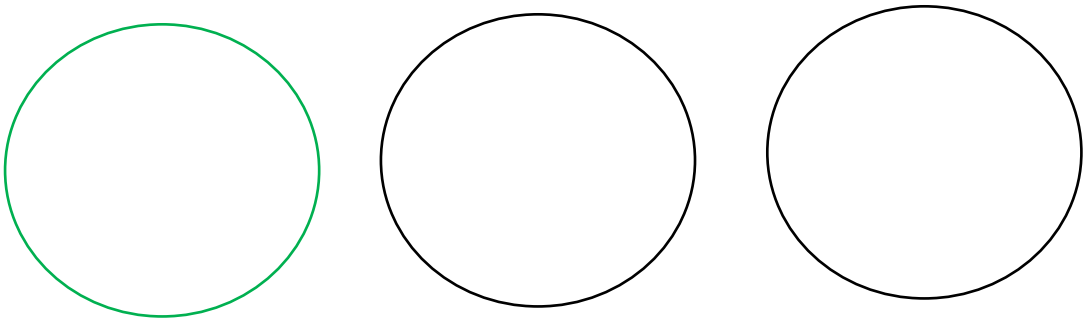

D) 1/3 of 12 is =_____

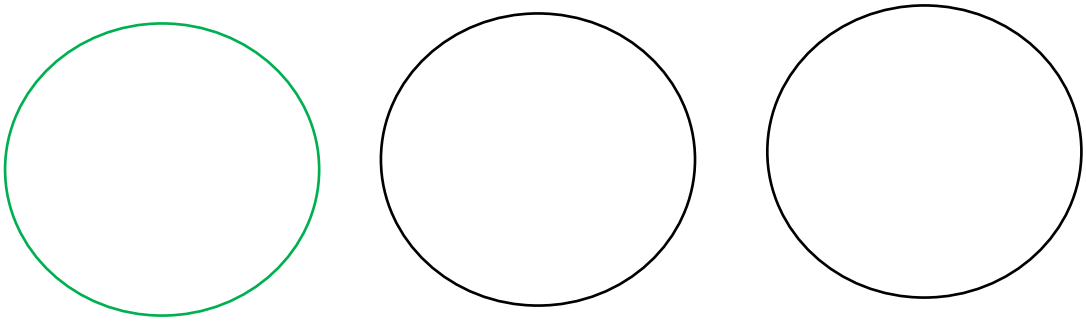