Task A

Arrays

Write a multiplication sentence for each array.

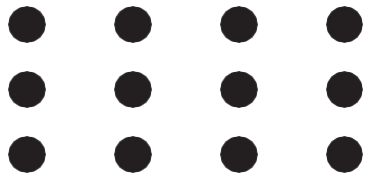	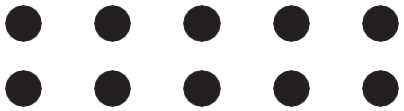	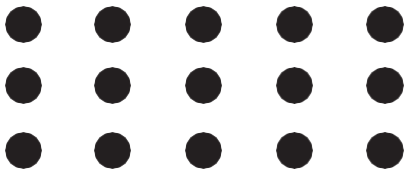
3 x 4 = 12 4 x 3 =12		
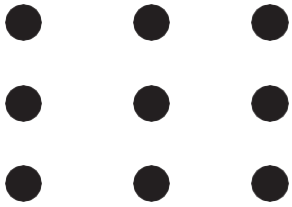	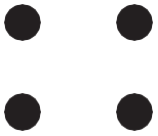	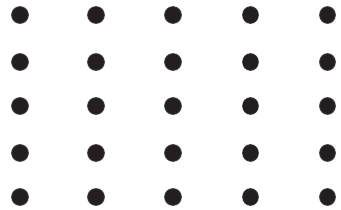

Task B (double)

Arrays

Write two multiplication sentences for each array.

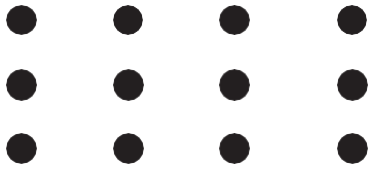	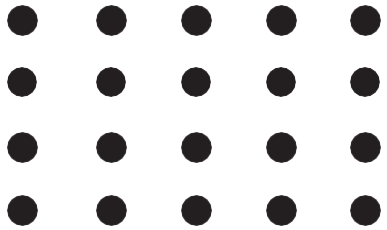	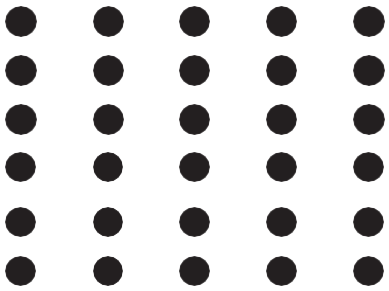
3 x 4 = 12 4 x 3 = 12		

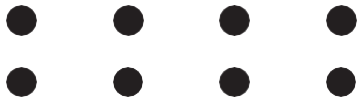	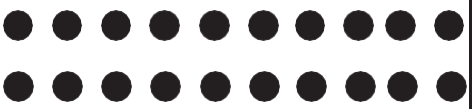	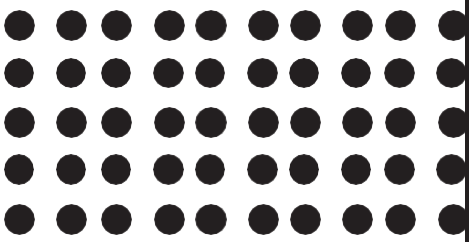

Arrays

Write four number sentences for each array.

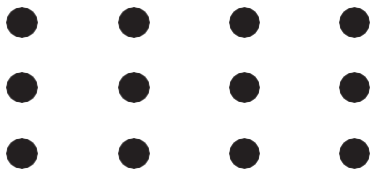	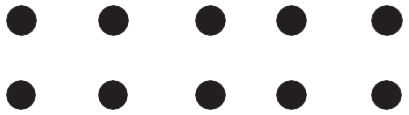	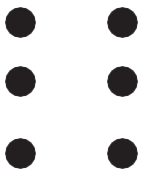
4 x 3 = 12 3 x 4 = 12		

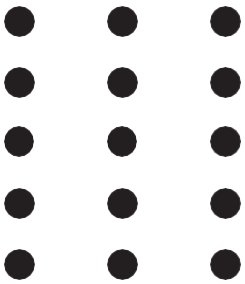	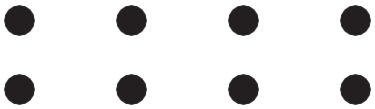	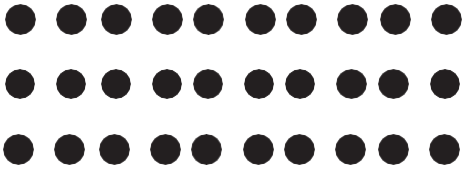

CHALLENGE!

Draw arrays for these number sequences.

6 x 3 = 18	5 x 2 = 10	3 x 1 = 3

4 x 10 = 40	2 x 2 = 4	7 x 5 = 35