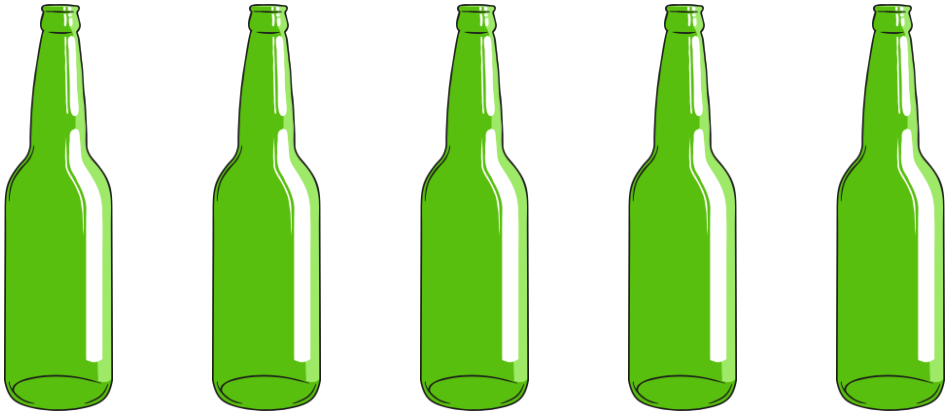

If you had 37 glass bottles and 13 of them smashed, how many of them would you have left?

twinkl.com

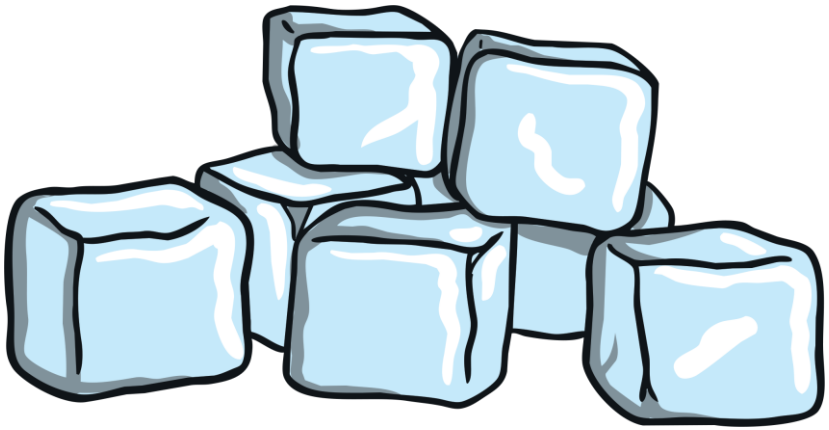

If you had 25 ice cubes and 12 of them melted, how many would you have left?

twinkl.com

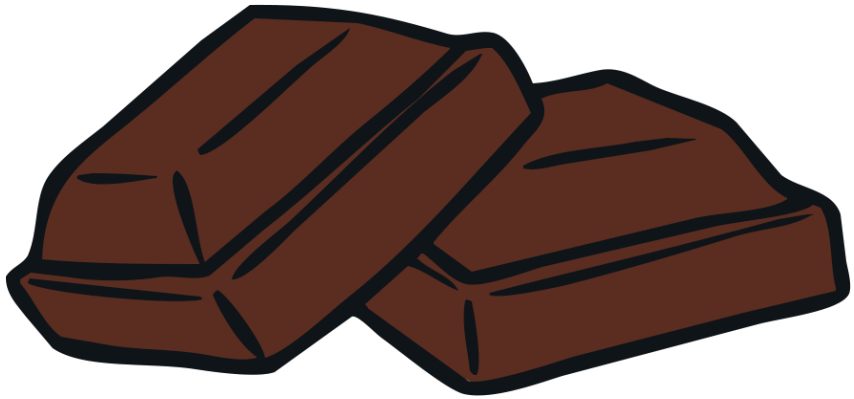

If you had 28 squares of chocolate and you ate 15 of them, how many would you have left?

twinkl.com

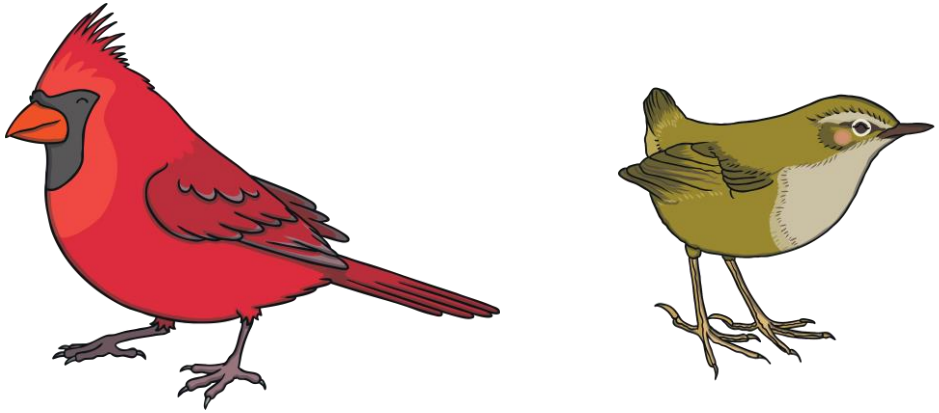

If you had 25 birds in your garden and 15 of them flew away, how many birds would you have left?

twinkl.com

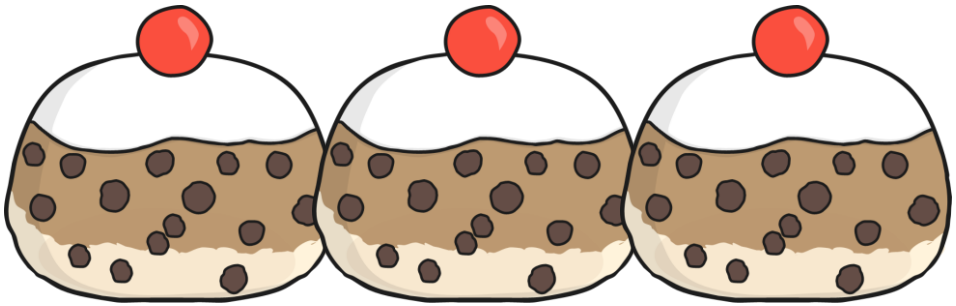

If you had 56 currant buns and 28 of them have been eaten, how many of them would you half left?

twinkl.com

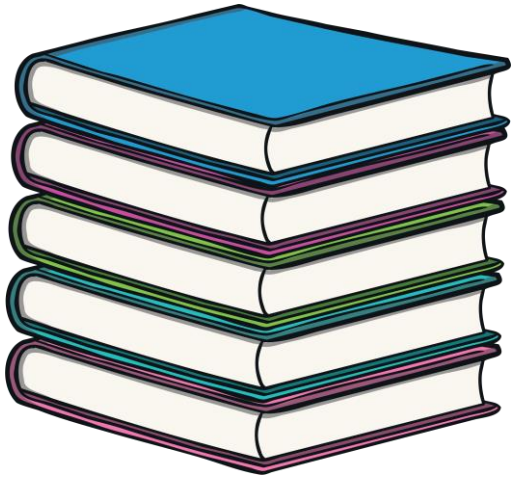

If you had 49 books and you have read 23 of them, how many would you have left?

twinkl.com

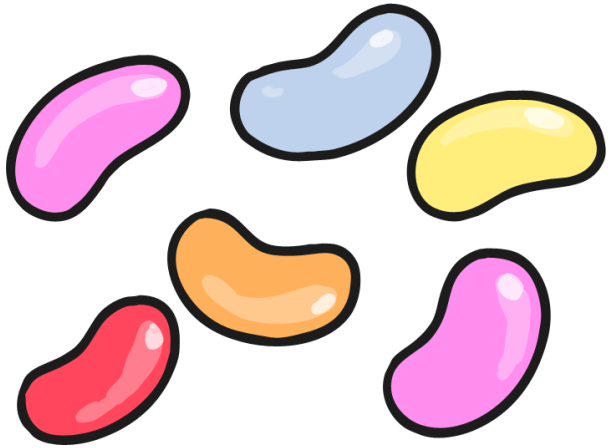

If you had 28 jelly beans and you have eaten 6 of them, how many would you have left?

twinkl.com

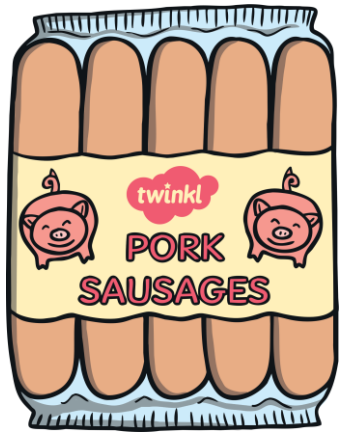

If you had 40 sausages in a pack and you have cooked 10 of them, how many sausages would you have left in the packet?

twinkl.com

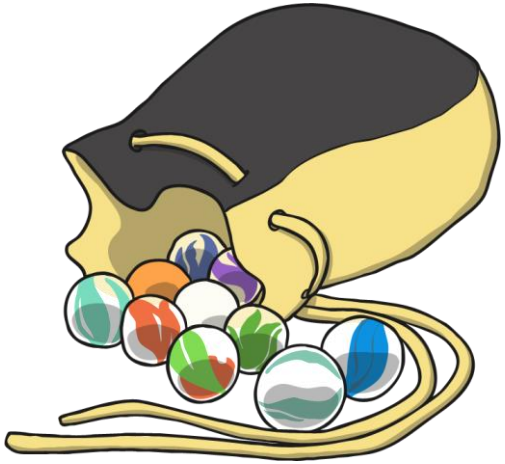

If you had 59 marbles and 19 of them rolled away, how many would you have left?

twinkl.com

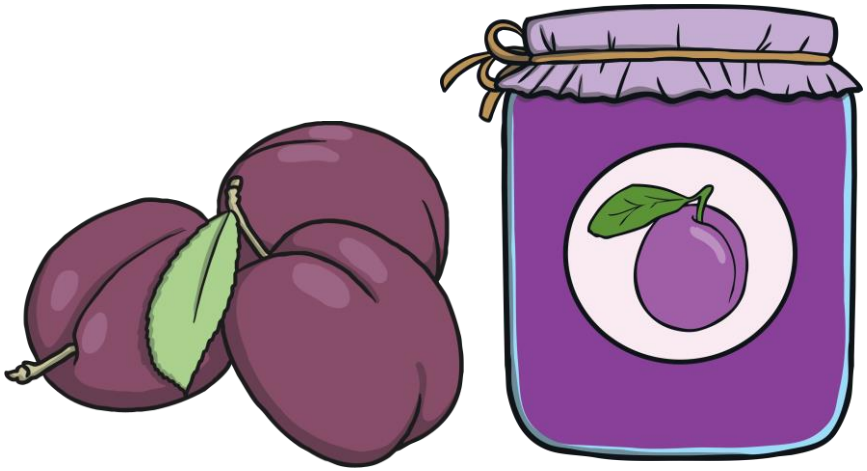

If you had 45 plums and you use 14 of them to make jam, how many would you have left?

twinkl.com

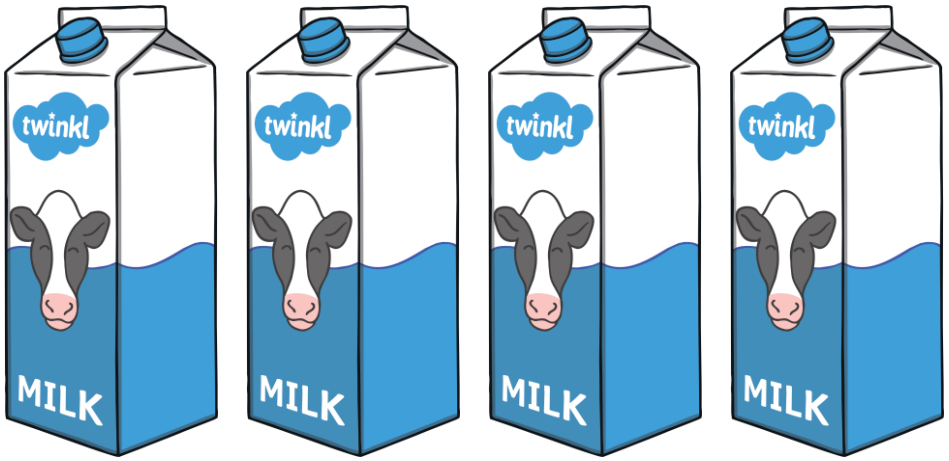

If you had 20 milk cartons and drink 2 of them, how many would you have left?

twinkl.com

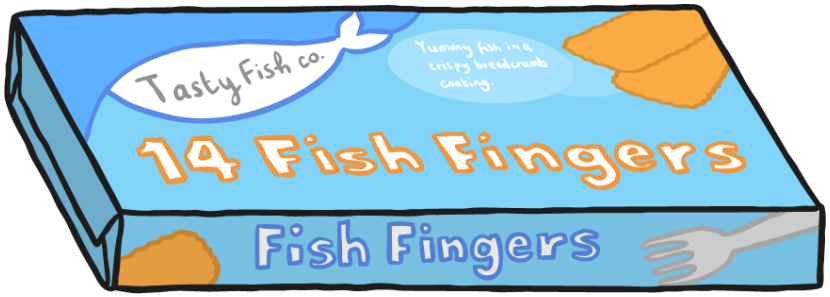

If you had 14 fish fingers in a box and you cooked 3 of them, how many fish fingers would you have left in the box?

twinkl.com