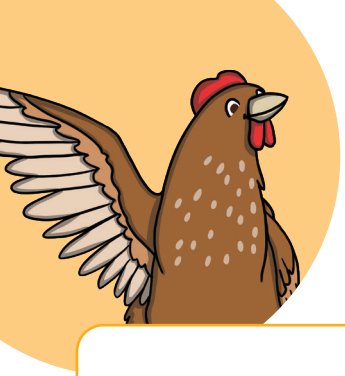

Cheep's Nest Comparing Numbers to 5 Activity

Cheep is counting the chicks in the nest. Can you help Cheep to compare the nests and say whether each nest has more, fewer or the same amount of chicks?

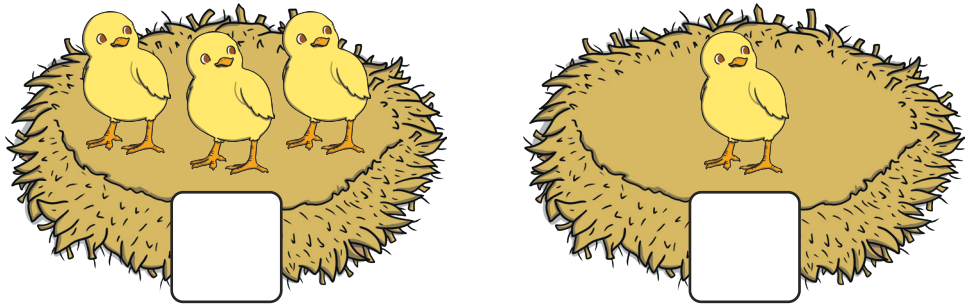

Which nest has **more** chicks? Circle it.

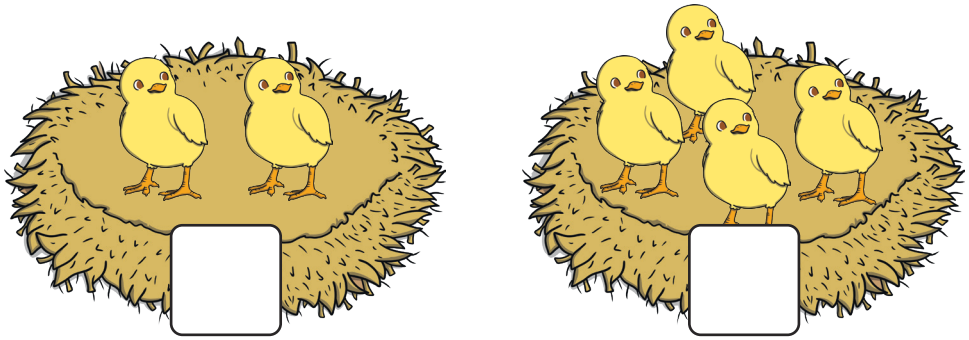

Which nest has **fewer** chicks? Circle it.

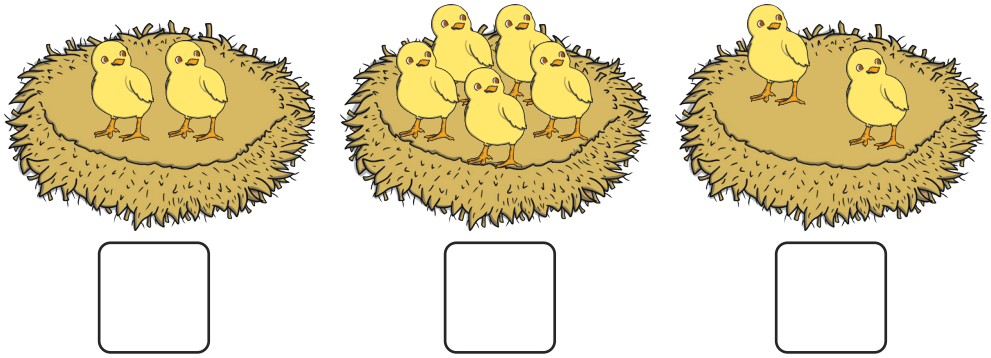

Which nests have the **same amount** of chicks? Circle them.

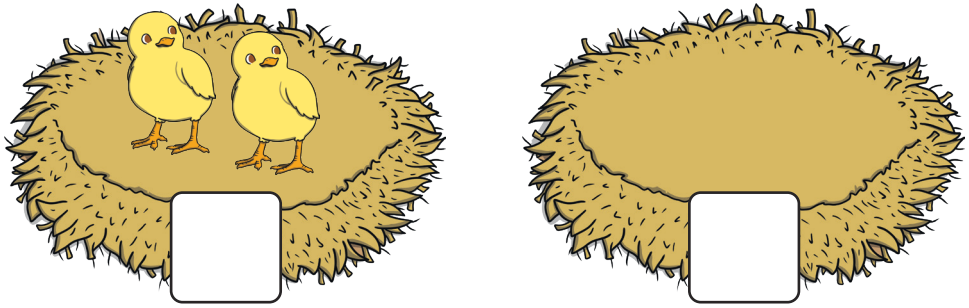

Challenge: Can you draw chicks in the empty nest so that it has **more** than this nest?