Number Bonds to 10 and 20 Using Number Shapes

Use the number shapes to help you practise your number bonds to 10 and 20.

1. 5 + _____ = 10
2. 9 + _____ = 10
3. 8 + _____ = 10
4. 4 + _____ = 10
5. 10 + _____ = 10
6. 3 + _____ = 10
7. 6 + _____ = 10
8. 2 + _____ = 10
9. 11 + _____ = 20
10. 19 + _____ = 20
11. 15 + _____ = 20
12. 9 + _____ = 20
13. 13 + _____ = 20
14. 10 + _____ = 20
15. 18 + _____ = 20
16.

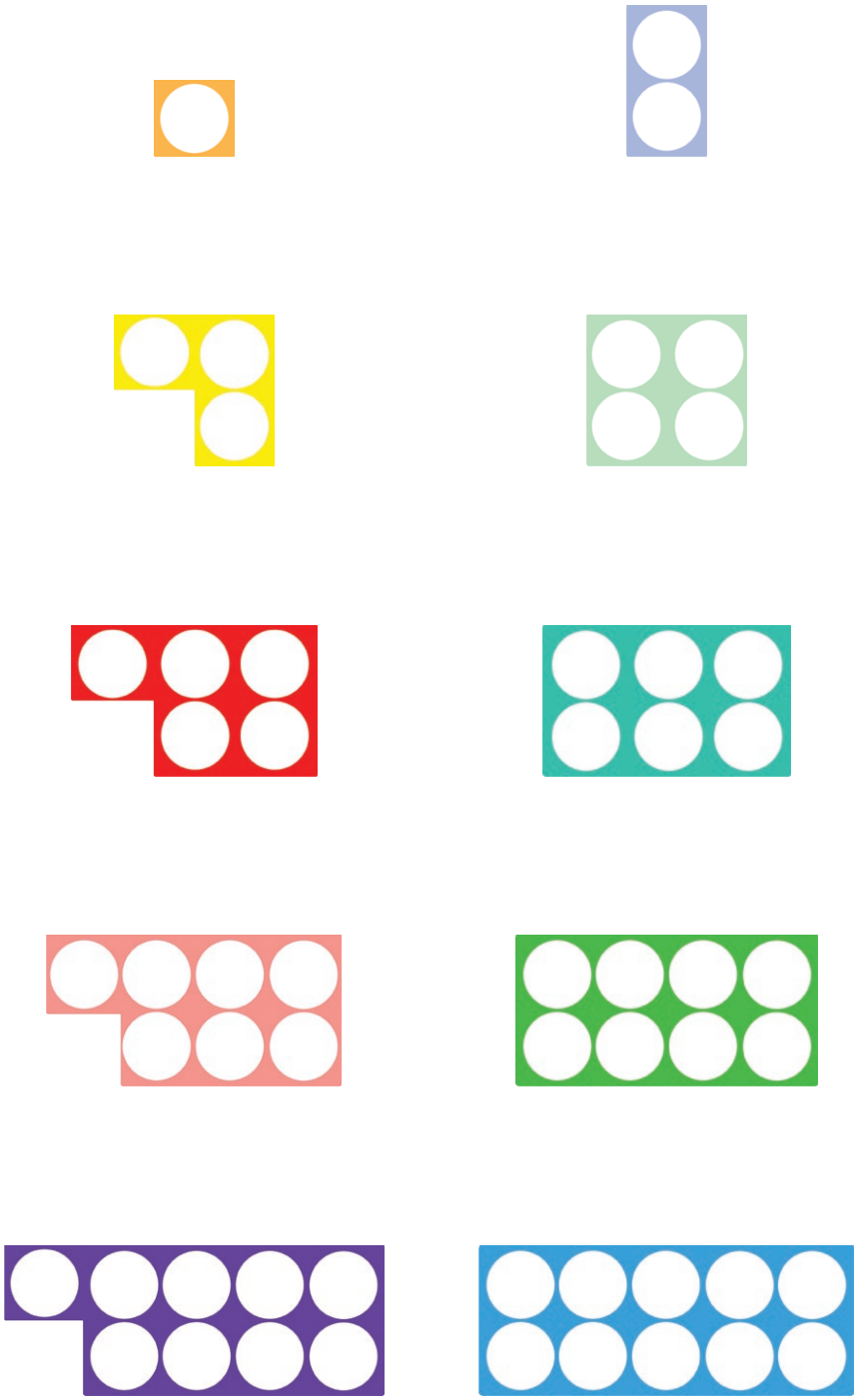

0 + _____ = 20

visit twinkl.com

Number Bonds to 10 and 20 Using Number Shapes

Extension:

Can you think of any other ways to make 10?

Can you think of any other ways to make 20?

visit twinkl.com

Number Bonds to 10 and 20 Using Number Shapes - Answers

Use the number shapes to help you practise your number bonds to 10 and 20.

1. 5 + **5** = 10
2. 9 + **1** = 10
3. 8 + **2** = 10
4. 4 + **6** = 10
5. 10 + **0** = 10
6. 3 + **7** = 10
7. 6 + **4** = 10
8. 2 + **8** = 10
9. 11 + **9** = 20
10. 19 + **1** = 20
11. 15 + **5** = 20
12. 9 + **11** = 20
13. 13 + **7** = 20
14. 10 + **10** = 20
15. 18 + **2** = 20
16.

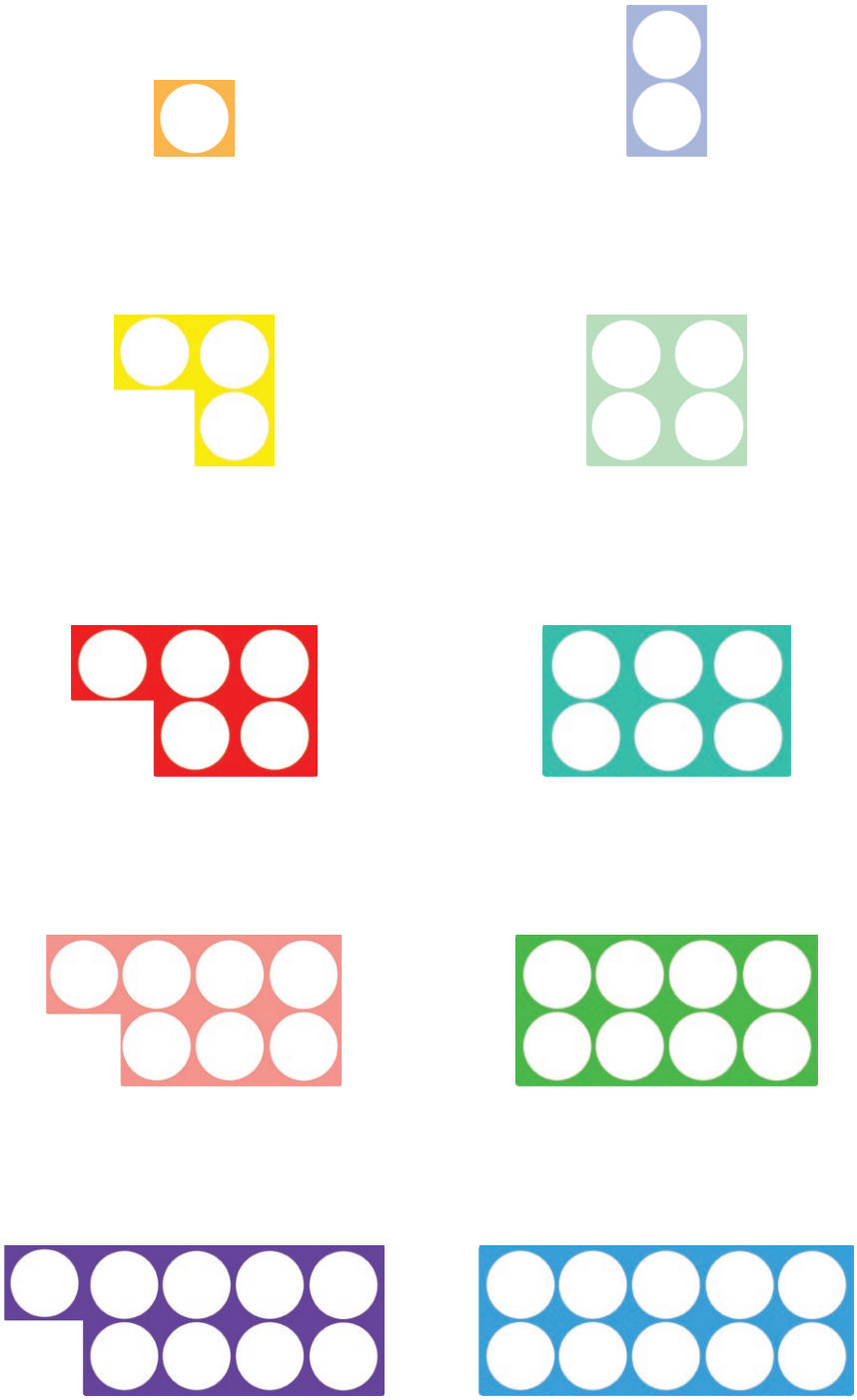

0 + **20** = 20

visit twinkl.com

Number Bonds to 10 and 20 Using Number Shapes - Answers

Extension:

Can you think of any other ways to make 10?

0 + 10 = 10

1 + 9 = 10

7 + 3 = 20

Can you think of any other ways to make 20?

1 + 19 = 20

2 + 18 = 20

3 + 17 = 20

4 + 16 = 20

5 + 15 = 20

6 + 14 = 20

7 + 13 = 20

8 + 12 = 20

12 + 8 =20

14 + 6 = 20

16 + 4 = 20

17 + 3 =10

20 + 0 = 20

visit twinkl.com