Number Shape Doubles within 20

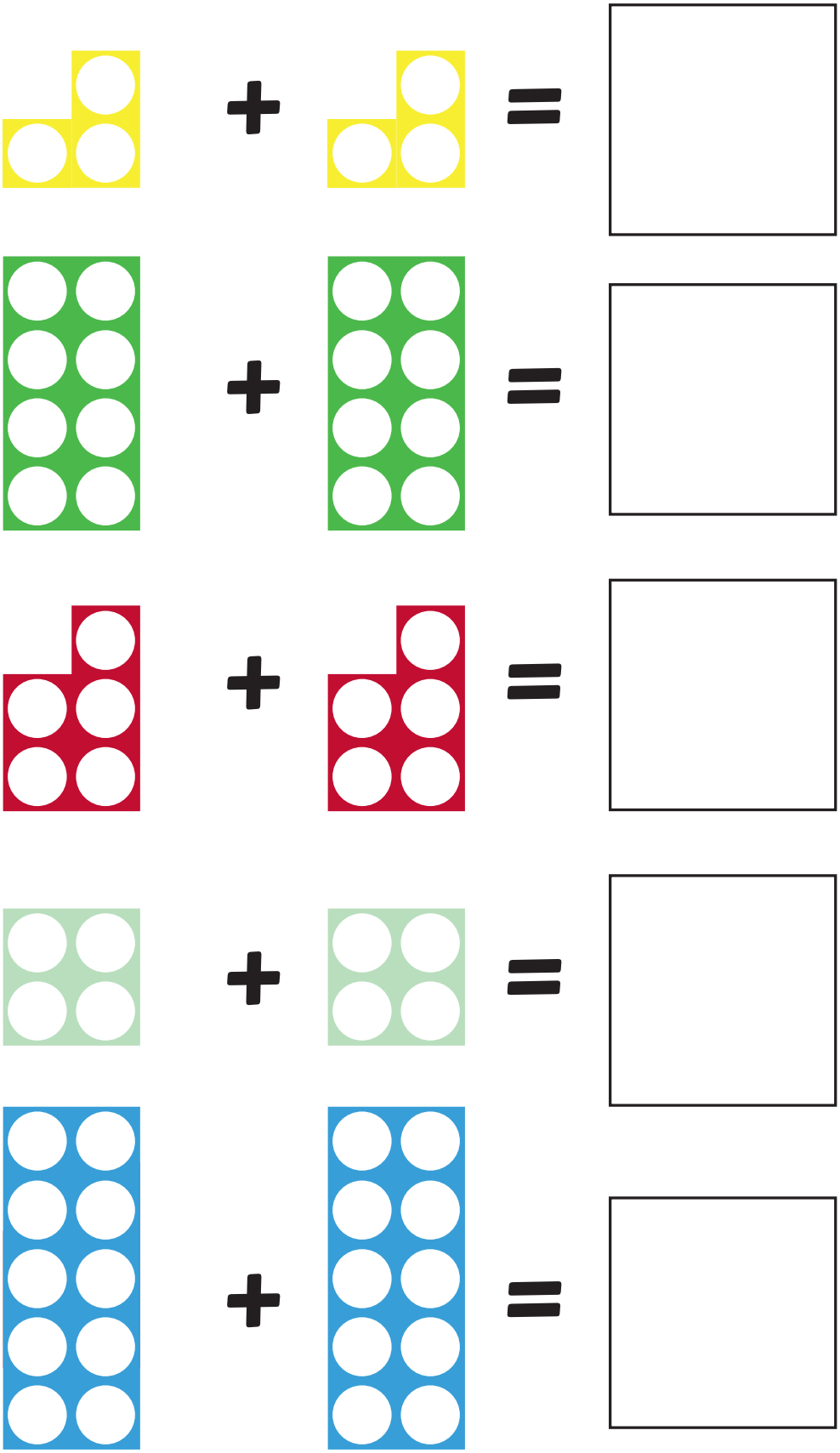

Use the number shapes to work out the answers to each doubling question.

Number Shape Doubles within 20

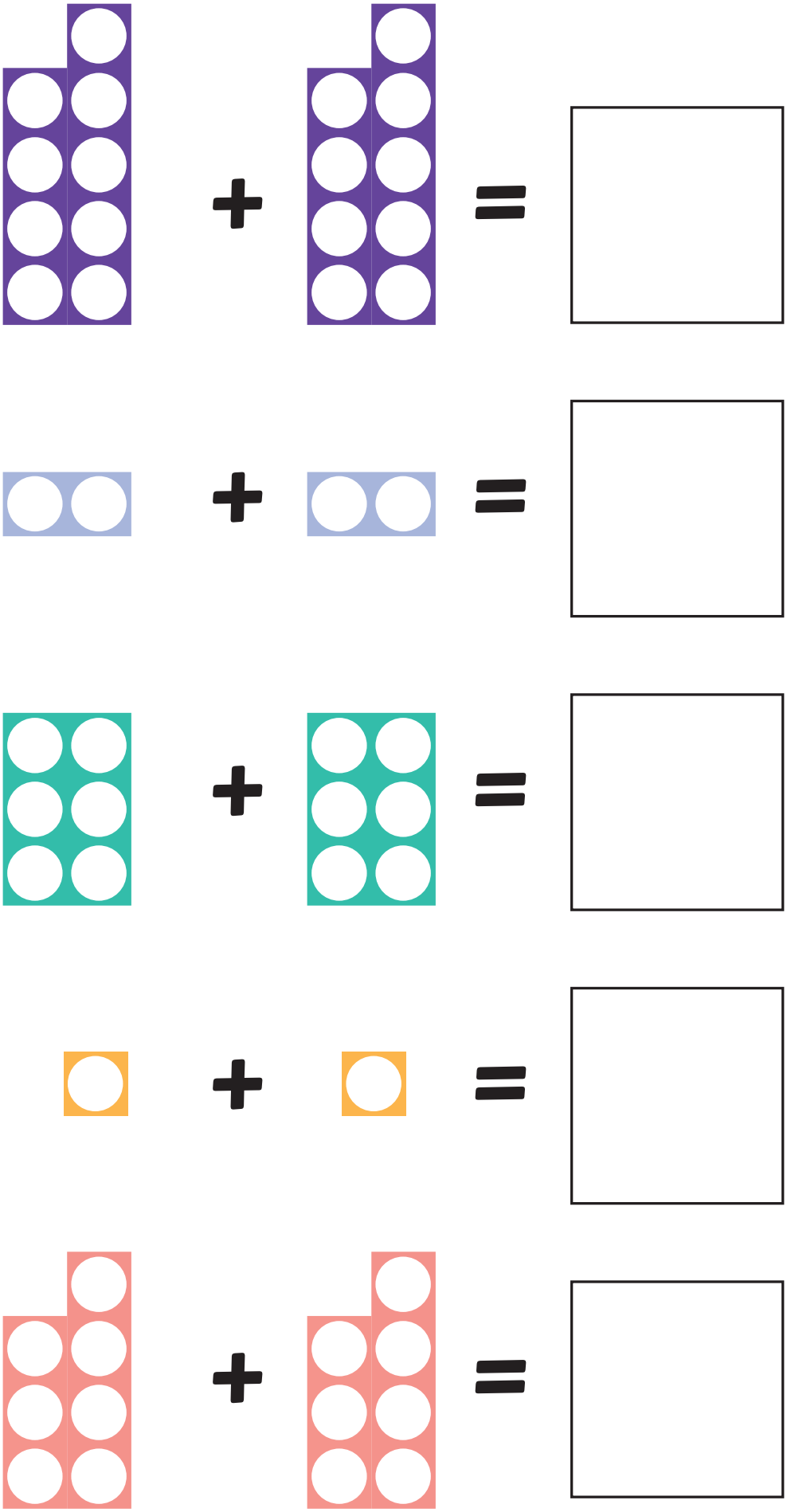