Missing Number Bonds of 10 Jigsaw Worksheet

Write in the missing number to make each jigsaw pair add to 10.

4			5
	7	6	
0			8
1		10	
	3		2

Can you think of two other number bonds of 10?

7	3	6	4	1	9

Missing Number Bonds of 10 Jigsaw Worksheet **Answers**

4	**6**
3	7
0	**10**
1	**9**
7	3

5	5
6	**4**
2	8
10	**0**
8	2

Can you think of two other number bonds of 10?

Answers will vary.

7	3	6	4	1	9